Time For Review!

Name:_____

Complete the chart for the shapes below.

Shape	Name	Number of Sides	Number of Vertices
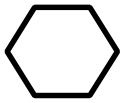			
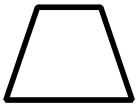			
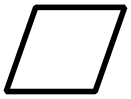			
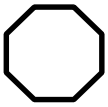			
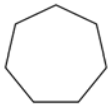			
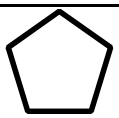			
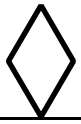			

Draw and name all of the 2D shapes that are **<u>quadrilaterals</u>**.
HINT: There are 5 of them!

over...

Circle the letters that show symmetry. Check using a Mira if you like.
For BONUS draw the lines of symmetry on the letters with a ruler.

M **D** **J**

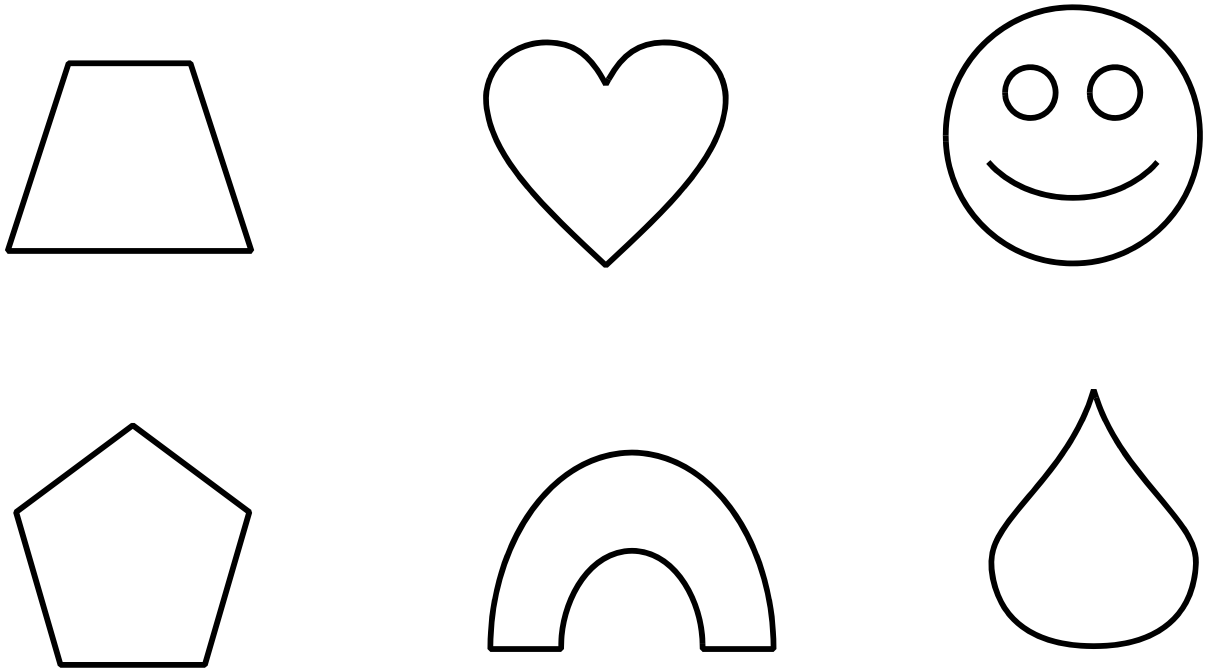

Draw the lines of symmetry with a ruler on the shapes below.

©Teacherfiles.com